DR. BABASAHEB AMBEDKAR TECHNOLOGICAL UNIVERSITY, LONERE

End Semester Examination – Winter 2018

Course: B. Tech in Computer Science and Engg **Sem:** III

Subject Name: Discrete Mathematics **Subject Code:** BTCOC302

Date: 03/12/2018 **Max Marks:** 60 **Duration:** 3 Hrs.

Instructions to the Students:

1. *Solve **ANY FIVE** questions out of the following.*
2. *Use of non-programmable scientific calculators is allowed.*
3. *Assume suitable data wherever necessary and mention it clearly.*

Marks

Q. 1 Solve Any Three of the following.

A) Let p and q be the propositions "Swimming at the New Jersey shore is allowed" and "Sharks have been spotted near the shore" respectively. Express each of these compound propositions as an English sentence. **4M**

a) $\neg q$ b) $p \rightarrow \neg q$ c) $p \leftrightarrow \neg q$ d) $\neg p \vee q$

B) Explain with example, notations used and mathematical expression to describe the following terms. **4 M**

i) Membership ii) Subset iii) Equality of two sets iv) Union

C) Use mathematical induction to show that $1+5+9+\ldots+(4n-3) = n(2n-1)$, $\forall n \geq 1, n \in Z$ **4M**

D) Explain Universal quantifiers and Existential quantifiers with example. What is De Morgan's law for quantifiers? **4M**

Q.2 Solve the following.

A) Check whether the relation R defined in the set {1, 2, 3, 4, 5, 6} is $R = \{ (a, b) : b = a+1 \}$ is reflexive, symmetric or transitive. Justify your answer. Find the relation Matrix. **6 M**

B) Explain surjective, injective, bijective and inverse function each with example. **6M**

Q. 3 Solve Any three of the following.

A) Explain the pigeonhole principle with example. **4M**

B) Find how many symbol codes can be formed if the first two symbols are letters and the next three are digits but no symbol is repeated? **4M**

C) What is the expansion of $(3x + y)^4$? **4M**

D) Determine the sequence $\{ a_n\}$ where $a_n = 3n$ for every non-negative integer, n is a solution of the recurrence relation $a_n = 2a_{n-1} - a_{n-2}$ for n = 2, 3, 4, … **4M**

Q.4 Solve the following.

A) Define Euler graph and Hamiltonian Graph. **6M**

i)For a given graph G :

(a) Find a Hamiltonian path that begins at A and ends at E.

(b) Find a Hamiltonian circuit that starts at A and ends with the pair of vertices E, A.

(c) Find a Hamiltonian path that begins at F and ends at G.

ii) For a given graph I find Eulerian path and Eulerian cycle.

4452706A15C42C8064EA682DAF0AC2F2

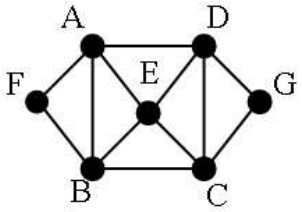

Graph: H

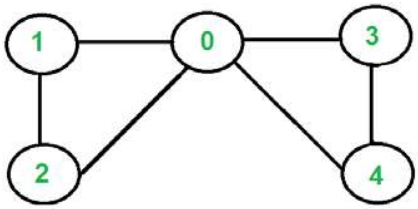

Graph: I

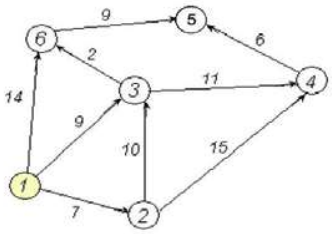

B) Find the shortest path in the given graph using Dijkstra shortest path algorithm. **6M**

Q. 5 Solve Any three of the following.

A) Show that a tree with n vertices has n-1 edges. **4M**

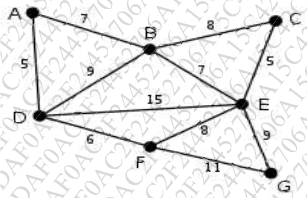

B) Find minimum spanning tree for the given graph using Prim's algorithm? **4M**

C) Define the following terms with reference to tree with example. **4M**

i)Level and Height of a tree ii)M-ary Tree iii) Eccentricity of a vertex

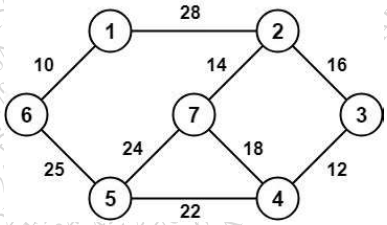

D) Construct the minimum spanning tree (MST) for the given graph using Kruskal's Algorithm. **4M**

Q. 6 Solve the following.

A) Define the following terms. **6M**

i)Algebraic Structures ii) Semi Groups iii) Monoids iv) Ring

v) Field vi) Group

B) For each of the following, determine whether the binary operation * is commutative or associative? **6M**

i) N is the set of natural numbers and $a * b = a + b + 2$ for $a, b \in N$

ii) On N where $a * b = \min(a, b+2)$

iii) On R where $a * b = a^b$

***** End *****